If these are 1 → What fraction are these? ↓	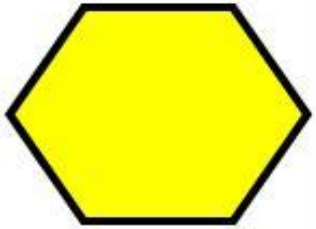	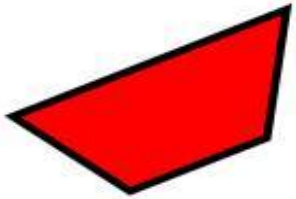	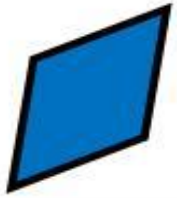	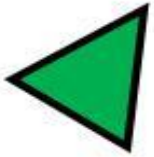
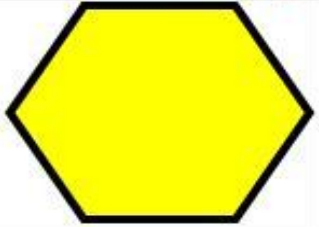				
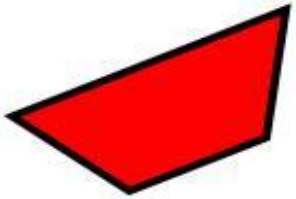				
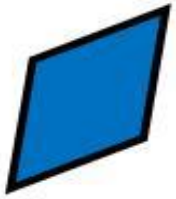				
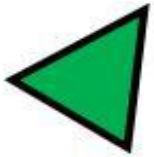				